Pinnacle EduCare
Dream it • Do it
JEE / NEET / Olympiads / Boards

Presents

# PTQE

Pinnacle Talent Quest Exam

# Success Starts with Self-Belief.

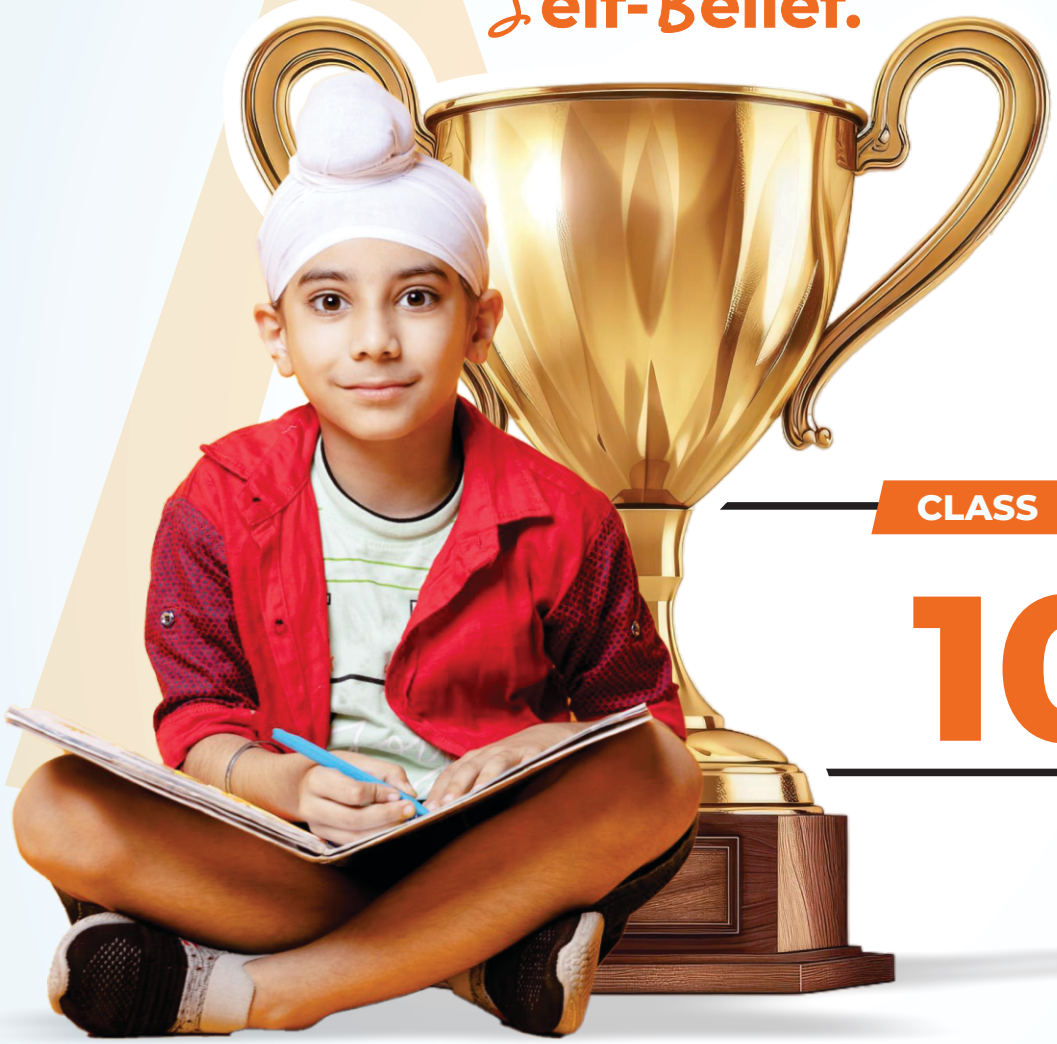

CLASS

# 10th

## SAMPLE TEST PAPER

**JEE | NEET | OLYMPIADS | BOARDS**

9815355955, 9041354955 | Sangrur, Punjab

## JEE MAINS & ADVANCE RESULT 2025

SANGRUR
TOPPER

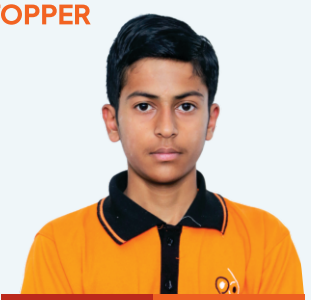

JEE MAIN 2025 99.85 %ile | JEE ADV 2025 58 AIR
SHIVAM KUMAR

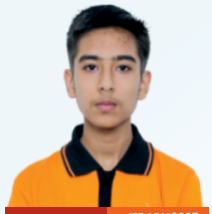

JEE MAIN 2025 99.79 %ile | JEE ADV 2025 483 AIR
SOHAM

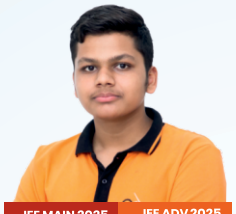

JEE MAIN 2025 99.73 %ile | JEE ADV 2025 1974 AIR
SANCHIT GOYAL

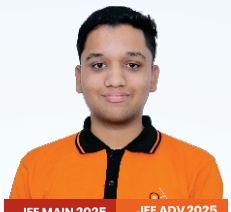

JEE MAIN 2025 99.81 %ile | JEE ADV 2025 4633 AIR
PRATHAM GOYAL

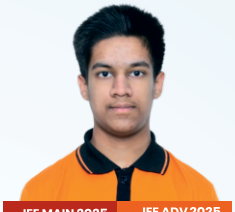

JEE MAIN 2025 99.73 %ile | JEE ADV 2025 9037 AIR
HARSH SINGLA

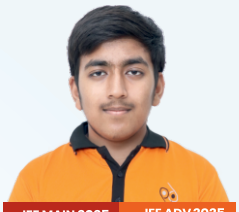

JEE MAIN 2025 98.59 %ile | JEE ADV 2025 11459 AIR
PRANEY BANSAL

## JEE MAINS & ADVANCE RESULT 2024

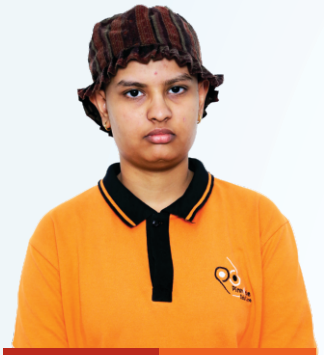

JEE MAIN 2024 99.98 %ile | JEE ADV 2024 958 AIR
100 %ile Chemistry
IIT DELHI
BHARTI GARG

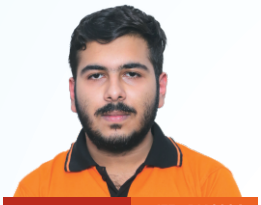

JEE MAIN 2024 99.92 %ile | JEE ADV 2024 4217 AIR
100 %ile Physics
IIT ROPAR
VIRAJ MANOCHA

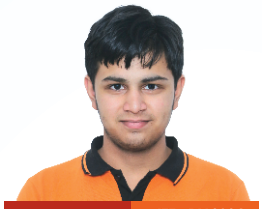

JEE MAIN 2024 99.70 %ile | JEE ADV 2024 8238 AIR
DTU DELHI
NAMAN JAIN

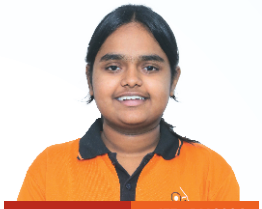

JEE MAIN 2024 99.54 %ile | JEE ADV 2024 9718 AIR
IIT ROORKEE
KHUSHBOO

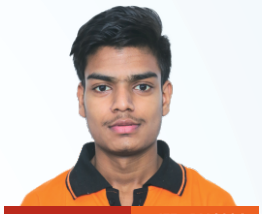

JEE MAIN 2024 99.14 %ile | JEE ADV 2024 9903 AIR
IIT ROPAR
ARSHIT GOYAL

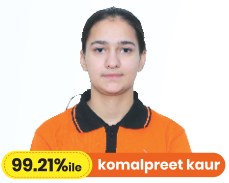

99.21%ile komalpreet kaur
IIIT Allahabad

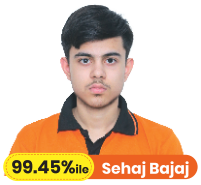

99.45%ile Sehaj Bajaj
PEC CHD.

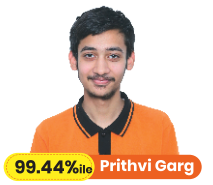

99.44%ile Prithvi Garg
PEC CHD.

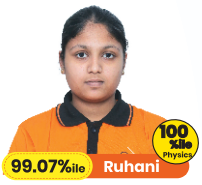

99.07%ile Ruhani
100 %ile Physics
NIT JALANDHAR

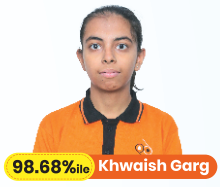

98.68%ile Khwaish Garg
NIT JALANDHAR

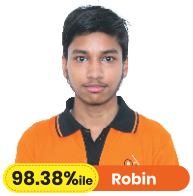

98.38%ile Robin
NIT JALANDHAR

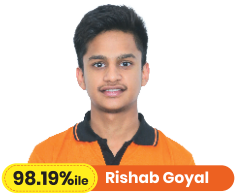

98.19%ile Rishab Goyal
NIT JALANDHAR

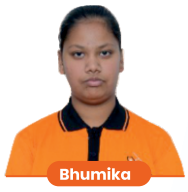

Bhumika
IIT BHUBANESWAR

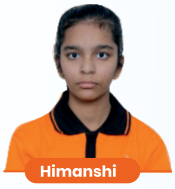

Himanshi
IIT MANDI

REMARKABLE
RESULTS
2024

## NEET RESULT

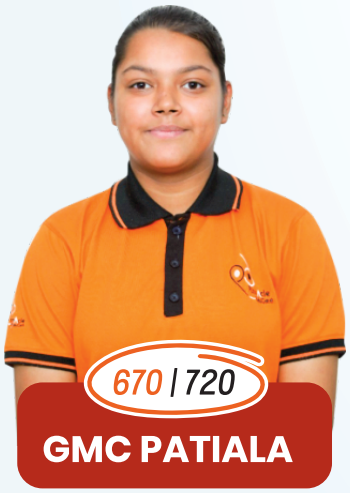

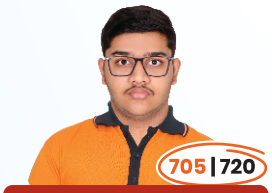

670 | 720
GMC PATIALA
Prachi

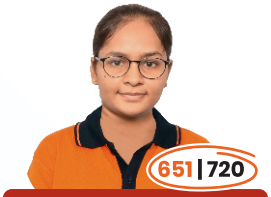

705 | 720
MAULANA AZAD DELHI
Saransh Garg

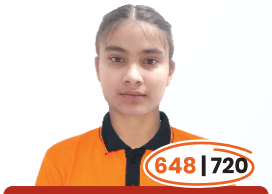

651 | 720
GMC PATIALA
Riya

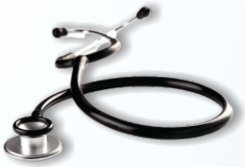

648 | 720
GMC PATIALA
Priyanka

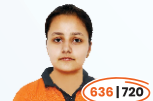

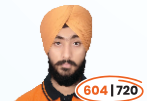

636 | 720
GMCH CHD
Bhawna

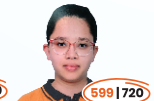

604 | 720
GMC PATIALA
Balwinder Singh

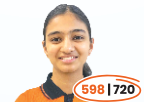

599 | 720
GMCH CHD
Aurya Aggarwal

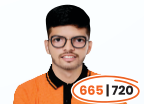

598 | 720
GMCH CHD
Chavvi

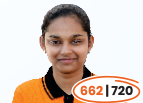

665 | 720
AIIMS-BILASPUR
Nitish Singla

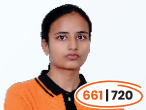

662 | 720
DMC-LUDHIANA
Arshita Aggarwal

661 | 720
AIIMS-BATHINDA
Anmoldeep Kaur


*Guru Nanak Colony, Sangrur, Punjab.*
98153-55955 | 90413-54955 | 90562-54955
pinnacloeducare.com
/pinnacle educare

Pinnacle EduCare
Dream it • Do it
JEE / NEET / Olympiads / Boards

Presents
# PTQE
Pinnacle Talent Quest Exam

# What Makes Pinnacle Unique?

- Best Faculty Team
- Hi-Tech Classrooms
- Customized Study material
- Personal Attention
- Unlimited Doubt Sessions
- Best Testing Methodology

Lecture recoding lab

Student Performance and Analysis Report

Revision Classes & Self Study Zones

Rich Library & Researched Study Modules

Online Testing Lab (CET)

Extra Support to weaker students

Smart & AC Classrooms

Objective Subjective

CCTV Campus

Biometric Attendance

## CLASSROOM PROGRAM

### 1 Comprehensive Classroom Lectures

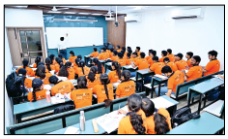

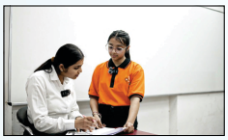

All classes at Pinnacle are conducted by highly qualified and experienced faculty members, mostly IITians. Each chapter is started at the grass root level and is dealt to an extent which is the requirement of competitive examinations, with an aim of enabling the students to develop a comprehensive view of the whole chapter with a thorough understanding.

### 2 Personalised Doubt Session

"If you ask a question, you may appear fool for some time, but if you don't, you'll remain a fool for whole life.
"System at Pinnacle encourages all students to ask their doubts and questions.

### 3 Regular Tests Online and Offline

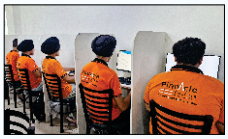

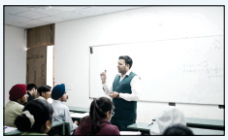

As JEE Mains and Advanced have gone completely online and NEET is in the pipeline, we have launched a dedicated online testing platform where students can practice over CBT (Computer Based Tests). The combination of online and offline testing modes based on latest JEE/NEET patterns ensure that students are at par with the recent changes. Students can check their test reports and performance analysis via a unique online login ID. Their results are also communicated to parents via SMS.

### 4 Addressing The board exam

Pinnacle has a very distinct methodology for preparing the students for competitive examinations while in full synchronization with Board Exams as well. Board level tests are conducted alongside the regularJEE/NEET tests and the copies are graded at very meticulous level by teachers. Students receive methodological tips so as to perform excellent in the board Exams as well.

## Section- A
## Science

This section contains **30 Multiple Choice Questions**. Each question has four options out of which **ONLY ONE** is correct.

1.

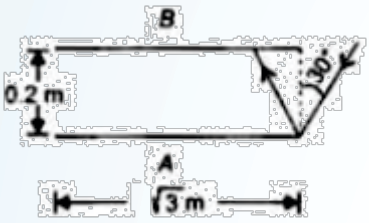

**Two plane mirrors A and B are aligned parallel to each other as shown in the figure. A light ray is incident at an angle 30 at a point just inside one end of A. The plane of incidence coincides with the plane of the figure. The maximum number of times the ray undergoes reflections (including the first one), before it emerges out, is:**

   (a) 17
   (b) 15
   (c) 13
   (d) 10

2.

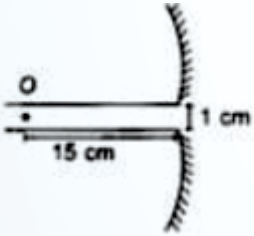

**A mirror is broken into two parts and these parts are separated by a distance of 1 cm as shown in figure. The focal length of the mirror is 10 cm. The distance between the images (in cm), formed by the two parts of mirror when the object is midway between the two principal axes are**

   (a) 4
   (b) 3
   (c) 2
   (d) 1

3. **A heater coil is cut into two equal parts and now connected in parallel and used in the heater the heat generated now will be:**
   (a) Doubled
   (b) Four times
   (c) One fourth
   (d) Halved

4.

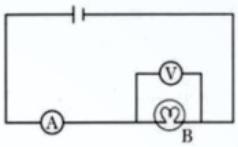

**The diagram given below shows a circuit containing a bulb B, a ideal voltmeter V and a ideal ammeter. The voltmeter reading is 5.6 volt and the ammeter reading is 7 ampere. Which of the following options is incorrect for the given circuit diagram?**

   (a) The resistance of the bulbs 0.6 ohm
   (b) The power of the bulb is 39.2 watt
   (c) The resistance of the circuit is 0.8 ohm
   (d) Potential difference across battery is 5.6V

5.

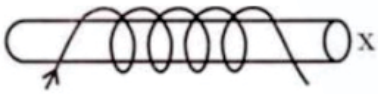

**In the given figure a solenoid wound on a core of soft iron. Polarity of end x when the current flows in the direction opposite to that as shown?**

   (a) North
   (b) South
   (c) South-north
   (d) North-south

6. **A body falls freely from a tower and travels a distance of 55 m inits last second. The height of the tower is:**
   (a) 154 m
   (b) 145 m
   (c) 180 m
   (d) 165 m

7. **The radius of the path of a charged particle in a uniform magnetic field is directly proportional to:**
   (a) Charge of the particle
   (b) Momentum of the particle
   (c) Energy of the particle
   (d) Intensity of feld

8. **A lens behaves as a converging lens in air and a diverging lens in water. The refractive index of lens must not be**
   (a) 1.2
   (b) 1.3
   (c) 1.1
   (d) 1.4

9. **In a neon gas discharge tube $Ne^{+}$ ions moving through a crosssection of the tube each second to the right is $2.9\times 10^{18}$ while $1.2\ \ 10^{18}$ electrons move towards left in the same time; the electronic**

charge being 1.6 $\times 10^{-19}$ C the net electric current is:

(a) 0.27 A to the right
(b) 0.66 A to the right
(c) 0.66 A to the left
(d) Zero

10. A short sighted person uses a spectacle of power -0.4 D to see very distant objects. How far can he see without using spectacle?
(a) 40 m
(b) 100 m
(c) 2.5 m
(d) 10 m

11. For the given reaction, match column I with column and mark the correct option from the codes given below
$Fe_2O_3 + xCO \rightarrow yFe + xCO_2$

| Column I | Column II |
|---|---|
| (1) Oxidizing agent | (i) 2 |
| (2) Reducing agent | (ii) 3 |
| (3) x | (iii) $Fe_2O_3$ |
| (4) y | (iv) CO |

(a) 1 – (iv); 2 – (iii); 3 – (ii); 4 – (i)
(b) 1 – (iv); 2 – (iii); 3 – (i); 4 – (ii)
(c) 1 – (iii); 2 – (iv); 3 – (ii); 4 – (i)
(d) 1 – (iii); 2 – (iv); 3 – (i); 4 – (ii)

12. Match column I with Column II and mark the correct option from the given codes.

| Column I | Column II |
|---|---|
| (1) $NaHCO_3$ | (i) used for disinfecting water |
| (2) $Na_2CO_3$ | (ii) used in soda –acid fire extinguishers |
| (3) $CaOCl_2$ | (iii) used for removing permanent hardness of water |
| (4) $CaSO_4.\frac{1}{2}H_2O$ | (iv) Used for making toys, materials for decoration |

(a) 1 – (iii); 2 – (i), 3 – (iv); 4 – (ii)
(b) 1 – (ii); 2 – (iii), 3 – (i); 4 – (iv)
(c) 1 – (iii); 2 – (ii), 3 – (i); 4 – (iv)
(d) 1 – (i); 2 – (ii), 3 – (iv); 4 – (iii)

13. A water insoluble substance 'X' on reacting with dilute $H_2SO_4$ released a colorless and odorless gas 'Y'. When this gas was passed through lime water, it initially became milky due to the formation of 'Z' and the milkness disappeared when the gas pass in excess & form 'R'. X, Y, Z & R are respectively
(a) Limestone, Carbonic acid, Carbon dioxide, Calcium bicarbonate
(b) Quick lime, Limestone, Carbon dioxide, Calcium bicarbonate
(c) Limestone, Carbon dioxide, Calcium bicarbonate, Calcium hydroxide
(d) Limestone, Carbon dioxide, Limestone, Calcium bicarbonate

14. In the reaction, $CO_3^{2-} + H_2O \rightarrow HCO_3^- + OH^-$ ,water is a
(a) Bronsted acid
(b) Bronsted base
(c) Conjugate acid
(d) Conjugate base

15.

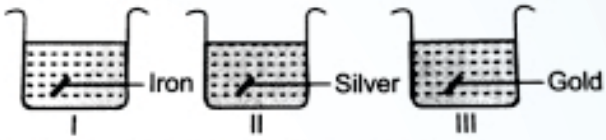

Vishakha took few wire pieces made up of different metals and placed them in blue solution of copper sulphate. What will be the colour of the solutions present in beakers I, II and III after half an hour?

(a) (i) → Green; (II) → Blue; (III) → Green
(b) (i) → Blue; (II) → Green; (III) → Green
(c) (i) → Green; (II) → Blue; (III) → Blue
(d) (i) → Blue; (II) → Blue; (III) → Blue

16. A person adds 1.71 gram of sugar ($C_{12}H_{22}O_{11}$) in order to sweeten his tea. The number of carbon atoms added are
(mol. mass of sugar = 342)
(a) $3.6\times10^{22}$
(b) $7.2\times10^{22}$
(c) 0.05
(d) $6.6\times10^{22}$

17. Oxidation is process which involves:
(a) Addition of oxygen
(b) Removal of hydrogen
(c) Loss of electrons
(d) All are correct

18. For the following reaction
$$2Pb(NO_3)_{\underline{P}} \xrightarrow{\Delta} 2PbO_{\underline{Q}} + \underline{R}NO_2 + \underline{Z}O_2$$
$$\frac{P\times R}{Q+Z} \text{ is}$$
(a) 3
(b) 4
(c) 1
(d) 5

19. The pH number of liquid tells its level of acidity or alkalinity. Some chemicals have different Colours when put into liquids with different levels of acidity. These chemicals are called indicators. The following table shows the colour changes that occur with four different acid-base indicators.

| Indicator | Colour of Indicator | | | | | | | | | | | | | |
|---|---|---|---|---|---|---|---|---|---|---|---|---|---|---|
| | Acidic | | | | | | pH | | | | | | Basic | |
| | 1 | 2 | 3 | 4 | 5 | 6 | 7 | 8 | 9 | 10 | 11 | 12 | 13 | 14 |
| A | red | | | | | | | blue | | | | | | |
| B | clear | | | | | | | | | | pink | | | |
| C | red | | | | | orange | | | | | | | | |
| D | yellow | | | | | | | purple | | | | | | |

Four liquids a, b, c and d were tested with indicators A, B, C and D. The results are recorded Below. Which liquid has the highest pH?

| | Colour of indicator | | | |
|---|---|---|---|---|
| Liquid | Indicator A | Indicator B | Indicator C | Indicator D |
| (a) | Blue | clear | orange | purple |
| (b) | Blue | pink | orange | purple |
| (c) | Red | clear | red | yellow |
| (d) | Red | clear | orange | yellow |

20. If $H^+$ ion concentration of a solution is increased 10 times its pH will
    (a) Increases by 1
    (b) Remains unchanged
    (c) Decreases by 1
    (d) Increases by 10
21. Which one of the following statements is correct?
    Statement 1: In aerobic respiration, 38 molecules of ATP are produced by complete oxidation of one gram – mole of glucose.
    Statement 2: In anaerobic respiration only 2 molecules of ATP are formed.
    (a) Statement 1
    (b) Statement 2
    (c) Both the statement are correct
    (d) Both statements are in correct
22. What is the function of blood?
    (a) Transportation of respiratory gases
    (b) Regulation of body temperature.
    (c) Transportation of waste products.
    (d) All the above
23. Which of the following is the correct sequence of the processes taking place in nutrition in animals?
    (a) Ingestion, Assimilation, Digestion, Absorption, Egestion
    (b) Assimilation, Absorption, Ingestion, Digestion, Egestion
    (c) Ingestion, Digestion, Absorption, Assimilation, Egestion
    (d) Ingestion, Digestion, Assimilation, Absorption, Egestion
24. The nephrons and alveoli are common in their
    (a) Structural anatomy
    (b) Functional similarity in elimination of nitrogenous waste
    (c) Functional similarity in elimination of metabolic waste
    (d) Surface area for exchange of material
25. Which metal is associated with haemoglobin?
    (a) Copper
    (b) Iron
    (c) Aluminium
    (d) Potassium
26. The xylem in plants are responsible for
    (a) Transport of food
    (b) Transport of water only
    (c) Transport of water and dissolved minerals in solution form
    (d) Transport of food in glucose form
27. In a monohybrid cross between two heterozygous individuals, percentage of pure homozygous individuals obtained in F1 generation is
    (a) 25%
    (b) 50%
    (c) 75%
    (d) 100%
28.

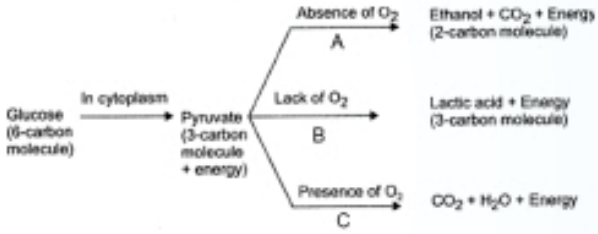

In the below reaction indicates the product of glucose breakdown under different conditions. Identify for the A, B, C respectively where these reactions are taking place

    (a) Mitochondria, Yeast, Muscles cells
    (b) Yeast, Mitochondria, Muscles cells
    (c) Mitochondria, Muscles cells, Yeast
    (d) Muscles cells, Yeast, Mitochondria
29. The genotype for the height of an organism is Tt. What conclusion may be drawn from this?
    (a) The allele for height has at least two different genes
    (b) There are at least two different alleles for the gene for height
    (c) There are two different genes for height, each having a single allele
    (d) There is one allele for height with two different forms.
30. Pure breeding pea plants with green pods are crossed with pure breeding pea plants with yellow pods. All the F1 generation plants have green pods. Plants from the F1 generation are allowed to be interbred. What colour of pods will be observed in F2 generation plants?
    (a) All green
    (b) All yellow
    (c) 1 green : 1 yellow

(d) 3 green : 1 yellow

## Section – B
## Mathematics

This section contains **20 Multiple Choice Questions**. Each question has four options out of which **ONLY ONE** is correct.

31. The length, breadth and height of a room are 8 m 25 cm, 6 m 75 cm and 4 m 50 cm respectively, then the longest rod which can measure the three dimensions of the room exactly:
(a) 65 cm
(b) 70 cm
(c) 75 cm
(d) 80 cm

32. The rationalizing factor of $\sqrt[5]{a^2b^3c^4}$ is_____
(a) $\sqrt[5]{a^3b^2c}$
(b) $\sqrt[4]{a^3b^2c}$
(c) $\sqrt[3]{a^3b^2c}$
(a) $\sqrt{a^3b^2c}$

33. If x and y are any positive integers, then $(x^2 - x) + (y^2 - y)$ is always:
(a) Even number
(b) Odd number
(c) Can't say
(d) Both even and odd are possible

34. Find the sum of
$$\frac{1}{3\times7}+\frac{1}{7\times11}+\frac{1}{11\times15}+....+\frac{1}{99\times103}$$
(a) $\frac{100}{309}$
(b) $\frac{101}{309}$
(c) $\frac{25}{309}$
(d) $\frac{105}{309}$

35. Find the greatest number that will divide 46, 91 and 181 so as to leave the same remainder in each case:
(a) 4
(b) 7
(c) 9
(d) 45

36.

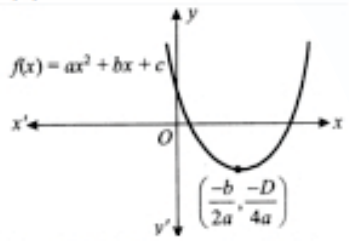

In figure shows the graph of the polynomial $f(x) = ax^2 + bx + c$. Then:

(a) a > 0, b > 0 and c > 0
(b) a > 0, b < 0 and c > 0
(c) a > 0, b < 0 and c < 0
(d) a > 0, b > 0 and c < 0

37. If $p(x) = x^3 + bx^2 + cx + 5$ has one zero $\sqrt{5}+2$ and b and c are rational numbers then find sum of other two zeros.
(a) $\sqrt{5}+7$
(b) $\sqrt{5}-7$
(c) $7+\sqrt{5}$
(d) $7-\sqrt{5}$

38. If $\alpha$ *and* $\beta$ are the zeros of $p(x) = 3x^2 - 5x + b$ then find the polynomial whose zeros are $\frac{1}{\alpha}$ and $\frac{1}{\beta}$:
(a) $k[bx^2 + 5x + 3]$
(b) $k[bx^2 - 5x + 3]$
(c) $k[x^2 - 5x + 9]$
(d) $k[x^2 - x + 1]$

39. If $11^7 + 4^7$ is divided by 15 then the remainder is:
(a) 0
(b) 1

(c) 2
(d) – 2

40. If $\sin\theta - \cos\theta = \sqrt{2}\sin(90° - \theta)$, then $\tan\theta =$
(a) $\sqrt{2} - 1$
(b) $\sqrt{2}$
(c) $1 - \sqrt{2}$
(d) $\sqrt{2} + 1$

41. If $\sin\theta + \sin^2\theta = 1$, then the value of $\cos^2\theta + \cos^4\theta$ is:
(a) 3
(b) 2
(c) 1
(d) 0

42. If $2^{\sin x + \cos y} = 1, 16^{\sin^2 x + \cos^2 y} = 4$ then values of sin x and cos y respectively are:
(a) $-\frac{1}{2}, \frac{1}{2}$
(b) $\frac{1}{2}, -\frac{1}{3}$
(c) 1, - 1
(d) $\frac{1}{\sqrt{2}}, \frac{-1}{\sqrt{2}}$

43. If $\operatorname{cosec}\theta + \sin\theta = 2$, then the value of $\operatorname{cosec}^{50}\theta + \sin^{50}\theta$ is....
(a) 2
(b) 100
(c) 0
(d) 50

44.

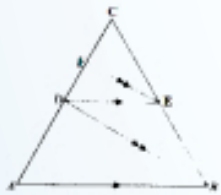

In the given figure, AB ∥ DE and BD ∥ EF, then:

(a) $AD^2 = CF \times AC$
(b) $DC^2 = CF \times AC$
(c) $CE^2 = DE \times BF$
(d) $EF^2 = BD.AB$

45.

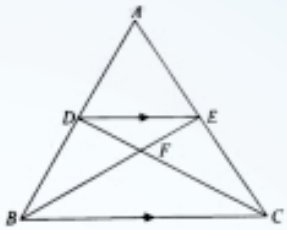

In the given figure DE||BC and AD:DB = 5 :4, find the ratio ar.(ΔCFB):ar. (ΔDEF)

(a) 5 :9
(b) 4 : 9
(c) 25 : 81
(d) 81 : 25

46. The graphs of the equations x – y = 2 and kx + y = 3, where k is a constant, intersect at the point (x, y) in the first quadrant, if and only if k is:
(a) Equal to -1
(b) Greater than – 1
(c) Less than $\frac{3}{2}$
(d) Lying between – 1 and $\frac{3}{2}$

47. Value of $[(0.111)^3 + (0.222)^3 - (0.333)^3 + (0.333)^2(0.222)]^2$
(a) 222
(b) 0
(c) 333
(d) 2

48. $(\sqrt[3]{3} + \sqrt[3]{2})(\sqrt[3]{9} + \sqrt[3]{4} - \sqrt[3]{6}) = ?$
(a) 5
(b) $\sqrt[9]{5}$
(c) $\sqrt[6]{5}$
(d) $\sqrt[3]{5}$

49. If the coordinates of the midpoints of the sides of a triangle are (1, 1), (2, - 3) and (3, 4), then the centroid of the triangle is:
(a) $\left(3, \frac{1}{3}\right)$
(b) $\left(1, \frac{2}{3}\right)$
(c) (3, 1)
(d) $\left(2, \frac{2}{3}\right)$

50. The condition of points (a, 0), (0, b) and (1, 1) lie on straight line will be:
(a) ab = 1

(b) $\frac{a+b}{ab}=1$

(c) a – b = 1

(d) $\frac{ab}{a-b}=1$

## Section – C
## Mental Ability

This section contains **10 Multiple Choice Questions**. Each question has four options out of which **ONLY ONE** is correct.

51. Complete the series.
5,6,10,19,35 ?
(a) 50
(b) 55
(c) 60
(d) 71

52. A letter number series is given with one or more terms missing as shown below. Choose the alternative next in the sequence.
A4X, D9U, G16R, _____
(a) K25P
(b) J25P
(c) J25O
(d) J25C

53. Direction: In a certain code language '782' means 'Flowers are beautiful' '692' means 'Roses are red'628 means 'Roses are 'beautiful'
Which number denotes 'Flowers'?
(a) 8
(b) 7
(c) 2
(d) 6

54. Anmol finds that he is twelfth from the right in a line of boys and fourth from the left, how many boys should be added to the line such that there are 35 boys in the line?
(a) 19
(b) 13
(c) 14
(d) 20

55. Given that
1. A is the mother of B
2. C is the son of A
3. D is the brother of E
4. E is the daughter of B
The grandmother of D is
(a) A
(b) B
(c) C
(d) E

56. Eight members of a group shake hand with one another once. How many hand shakes were done altogether.
(a) 64
(b) 16
(c) 28
(d) 18

57. P,Q,R,S,T,U,V and W are sitting around a round table in the same order, for group discussion at equal distance. Their positions are clockwise. If V sits in the north, then what will be the position of S?
(a) East
(b) South-east
(c) South
(d) South-west

58.

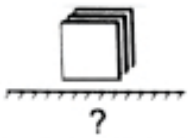

Observes the figure below:

First rotate the figure by 90° in clock-wise direction and find out its water reflection from the given alternatives

(a) 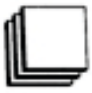

(b) 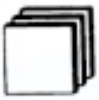

(c) 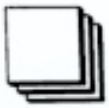

(d) 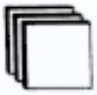

59.

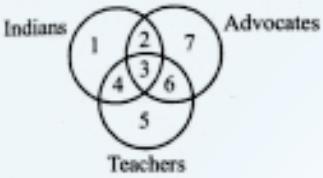

Which number space indicated Indian teachers who are also advocates?

(a) 2
(b) 3
(c) 4
(d) 6

60. Which one of the following diagram represents the correct relationship among
Colour, black and white

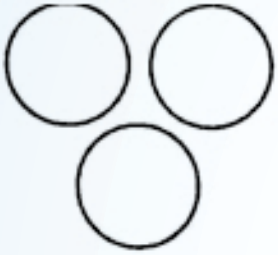

(a)

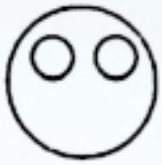

(b)

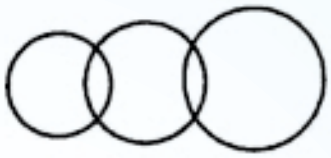

(c)

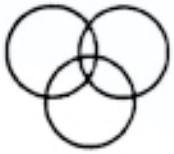

(d)

SPACE FOR ROUGH WORK

Pinnacle EduCare
Dream it • Do it
JEE / NEET / Olympiads / Boards

Presents
PTQE
Pinnacle Talent Quest Exam

# ANSWER KEY

| Que. | 1 | 2 | 3 | 4 | 5 | 6 | 7 | 8 | 9 | 10 | 11 | 12 | 13 | 14 | 15 | 16 | 17 | 18 | 19 | 20 |
|---|---|---|---|---|---|---|---|---|---|---|---|---|---|---|---|---|---|---|---|---|
| Ans. | b | b | b | a | a | c | b | d | b | c | c | b | d | a | c | a | d | b | b | c |
| Que. | 21 | 22 | 23 | 24 | 25 | 26 | 27 | 28 | 29 | 30 | 31 | 32 | 33 | 34 | 35 | 36 | 37 | 38 | 39 | 40 |
| Ans. | c | d | c | c | b | c | a | b | b | d | c | a | a | c | d | b | d | b | a | d |
| Que. | 41 | 42 | 43 | 44 | 45 | 46 | 47 | 48 | 49 | 50 | 51 | 52 | 53 | 54 | 55 | 56 | 57 | 58 | 59 | 60 |
| Ans. | c | | a | b | c | d | b | a | d | b | c | c | b | d | a | c | d | b | b | b |